Name _____ Date _____ Period _____

Explorers of North America

Use the presentation to fill in the chart below.

WHO is the Explorer?	**WHAT** country is this explorer from?	**WHERE** did they settle in North America?	**WHEN** did they travel to North America?	**WHY** did they travel to North America?	**HOW** did they interact with the Native Americans?
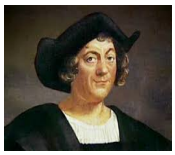 Columbus					
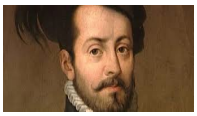 Cortés					
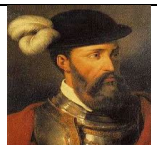 Pizarro					
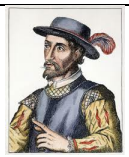 Ponce de Leon					
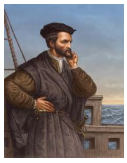 Cartier					
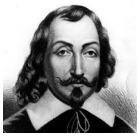 De Champlain					
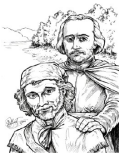 Marquette/ Juliet					

WHO is the Explorer?	**WHAT** country is this explorer from?	**WHERE** did they settle in North America?	**WHEN** did they travel to North America?	**WHY** did they travel to North America?	**HOW** did they interact with the Native Americans?
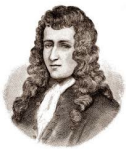 De Salle					
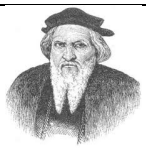 Cabot					
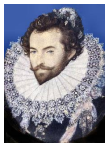 Raleigh					
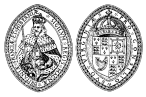 London Co.					
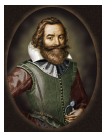 Smith/Rolfe					
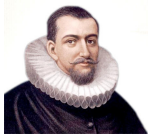 Hudson					

Directions: Look at the map you created in class titled, "European Exploration to North America." Answer the questions below.

1. Which explorer discovered land in North America the furthest south?

2. Which explorer discovered land in North America the furthest north?

3. Which explorer traveled down the Mississippi first?

4. Which explorer landed in current day Florida?

5. Which explorer landed closest to where we live today?